CLASS-I	TOPIC
SUBJECT-MATHS	NUMBERS & ADDITION

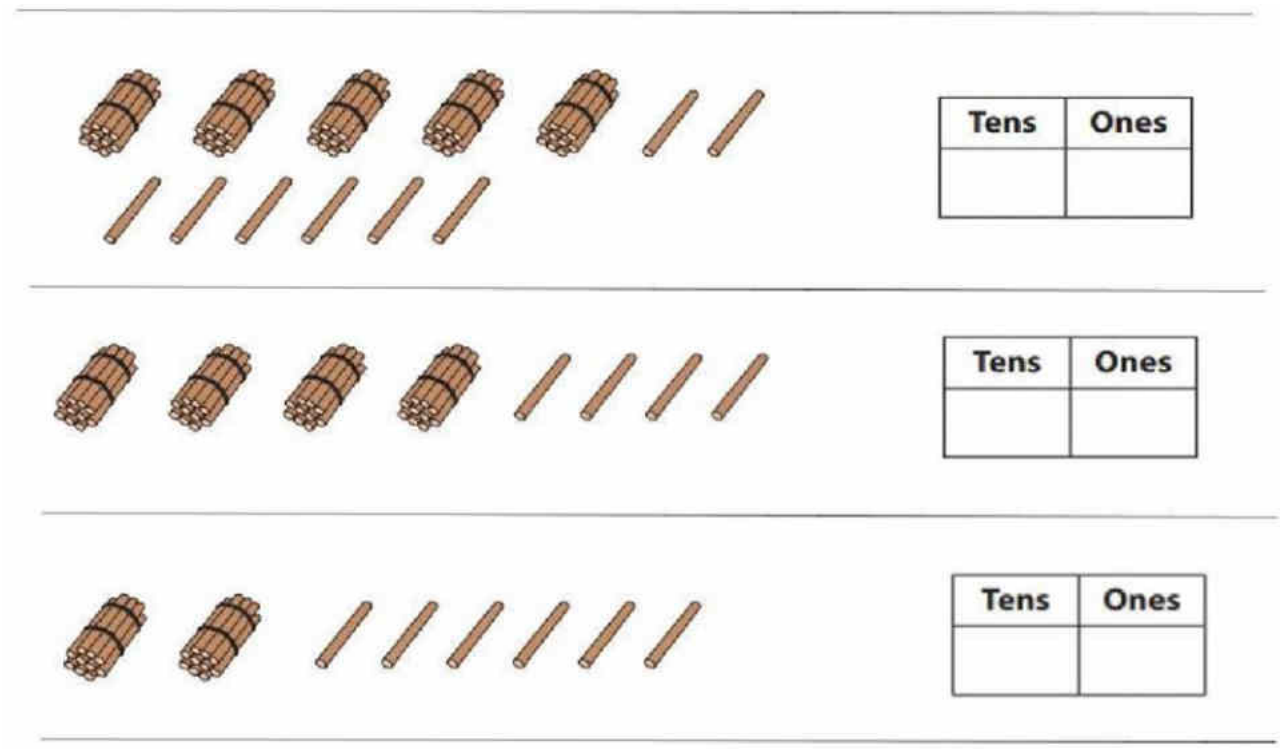

Q-1 Each bundle has 10 sticks. Count the sticks, and write the numbers of tens and ones.

Q-2 Arrange the numbers in Descending order.

27	45	83	72	43

23	50	48	32	74

Q-3 Arrange the numbers in Ascending order.

36	45	28	9	54

69	44	57	32	15

Q-4 Count the beads. Write the numbers and add them.

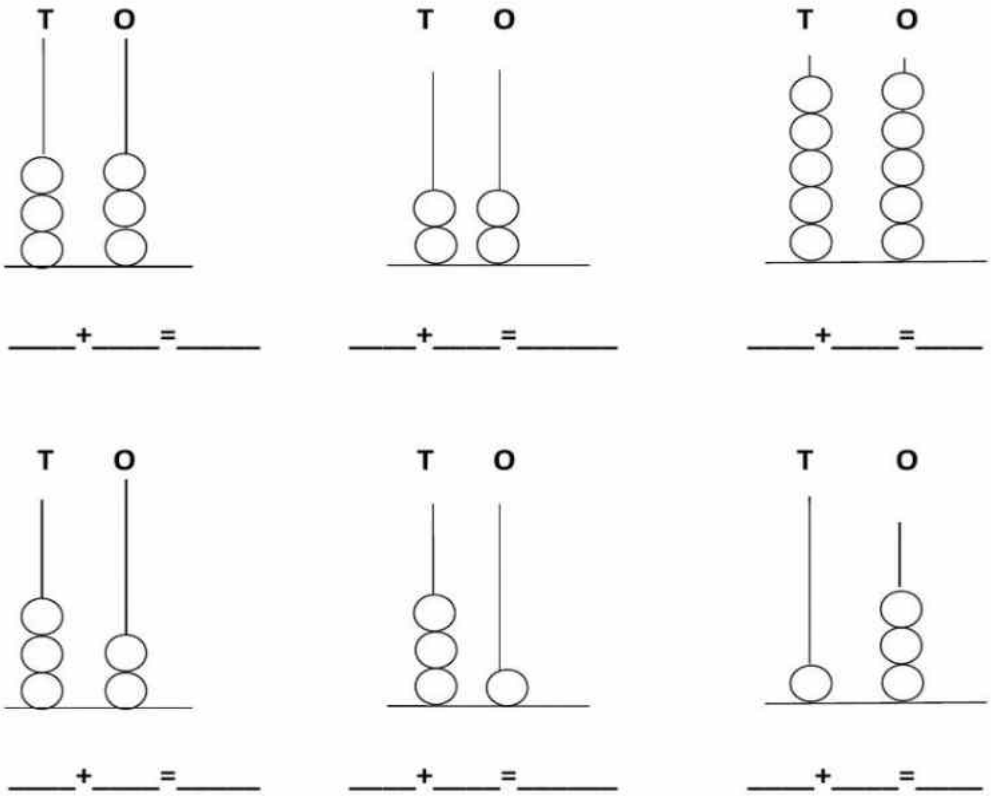

Q-5

Fill in the correct tens and ones for the given numbers:

a) 46 = _____ tens + _____ Ones

b) 50 = _____ tens + _____ Ones

c) 34 = _____ tens + _____ Ones