Numbers from Ten to Twenty

1 Count and write in tens and ones

(a) 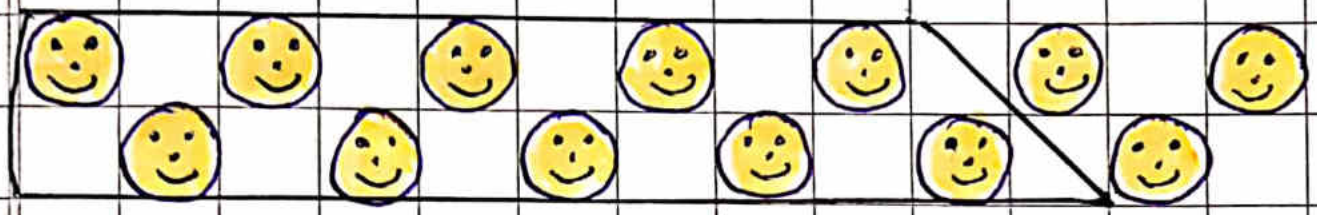

1 ten + 3 ones = 13

Total number of faces = 13

(b) 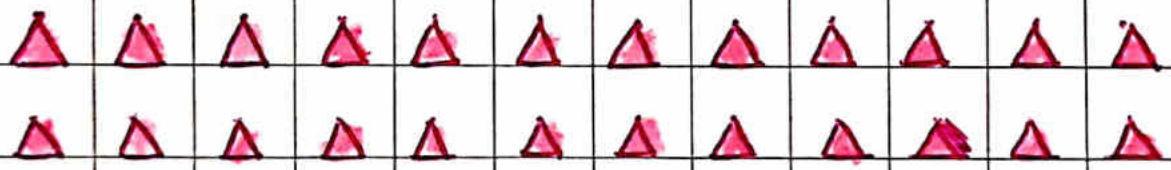

___ tens + ___ ones = ___

Total number of triangles = ___

(c) 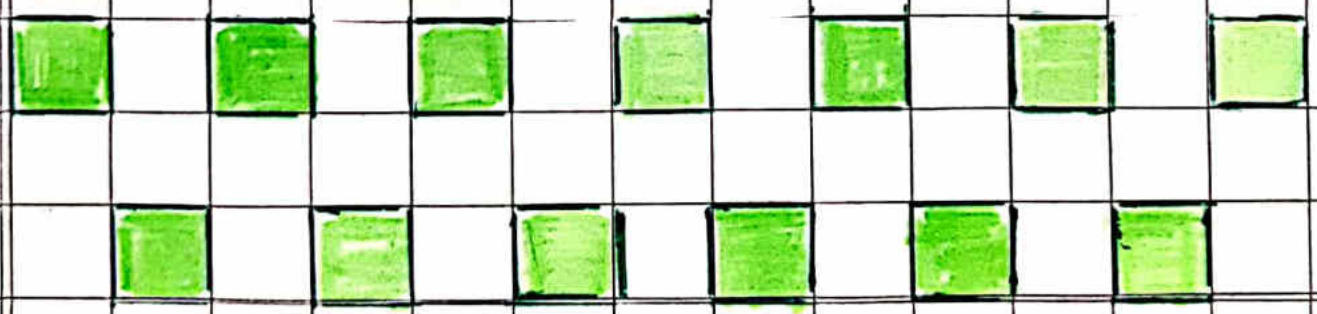

___ tens + ___ ones = ___

Total number of squares = ___

Scanned with CamScanner